REG. NO.:

NETTUR TECHNICAL TRAINING FOUNDATION

DIPLOMA IN TOOL ENGINEERING & DIGITAL MANUFACTURING – CP01

II SEMESTER PRACTICAL EXAMINATION – JULY 2023

SUBJECT: CAD-FUSION 360 **TIME: 2 H**

SUBJECT CODE: CP01205P **MARKS: 40**

SET 01

a)

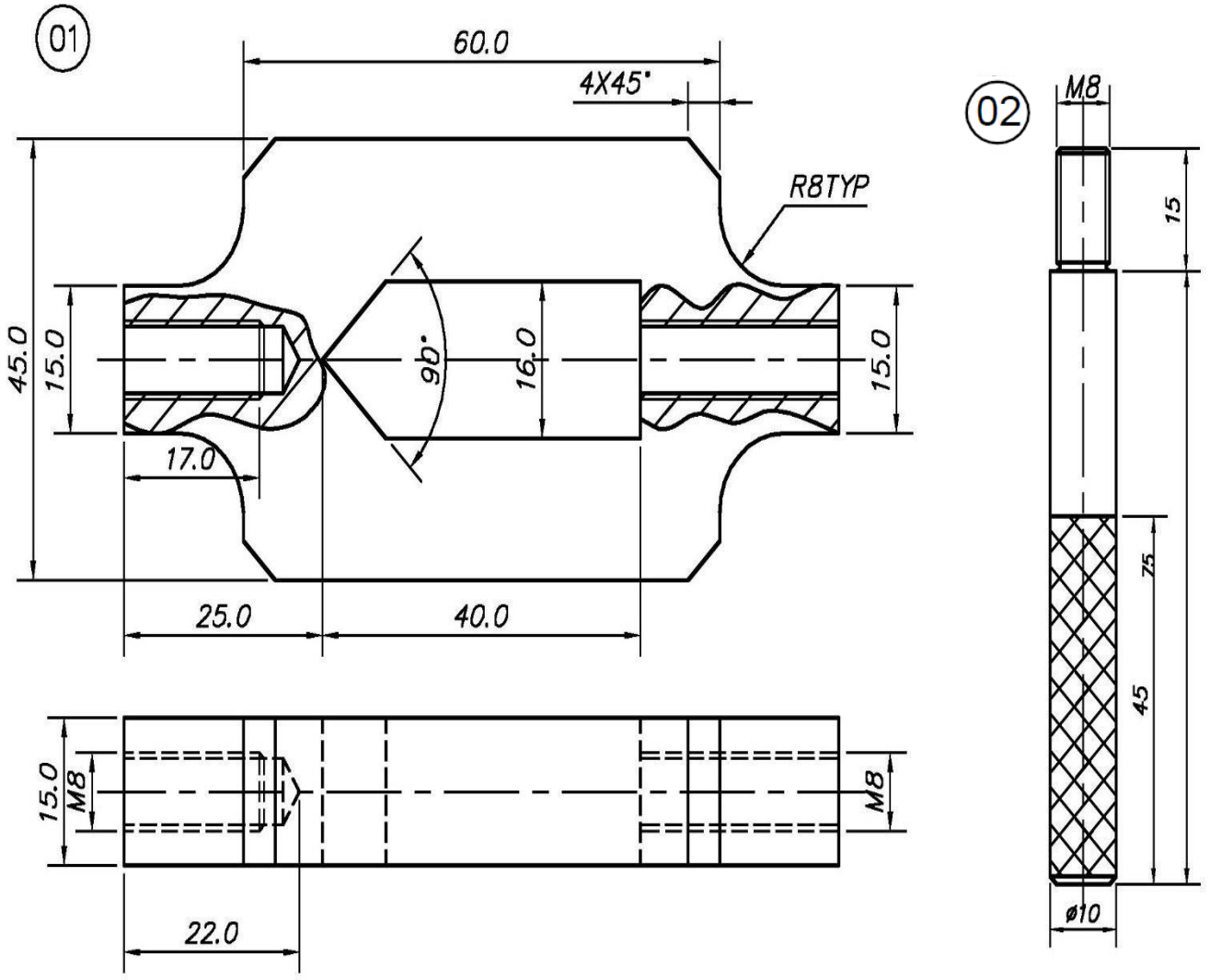

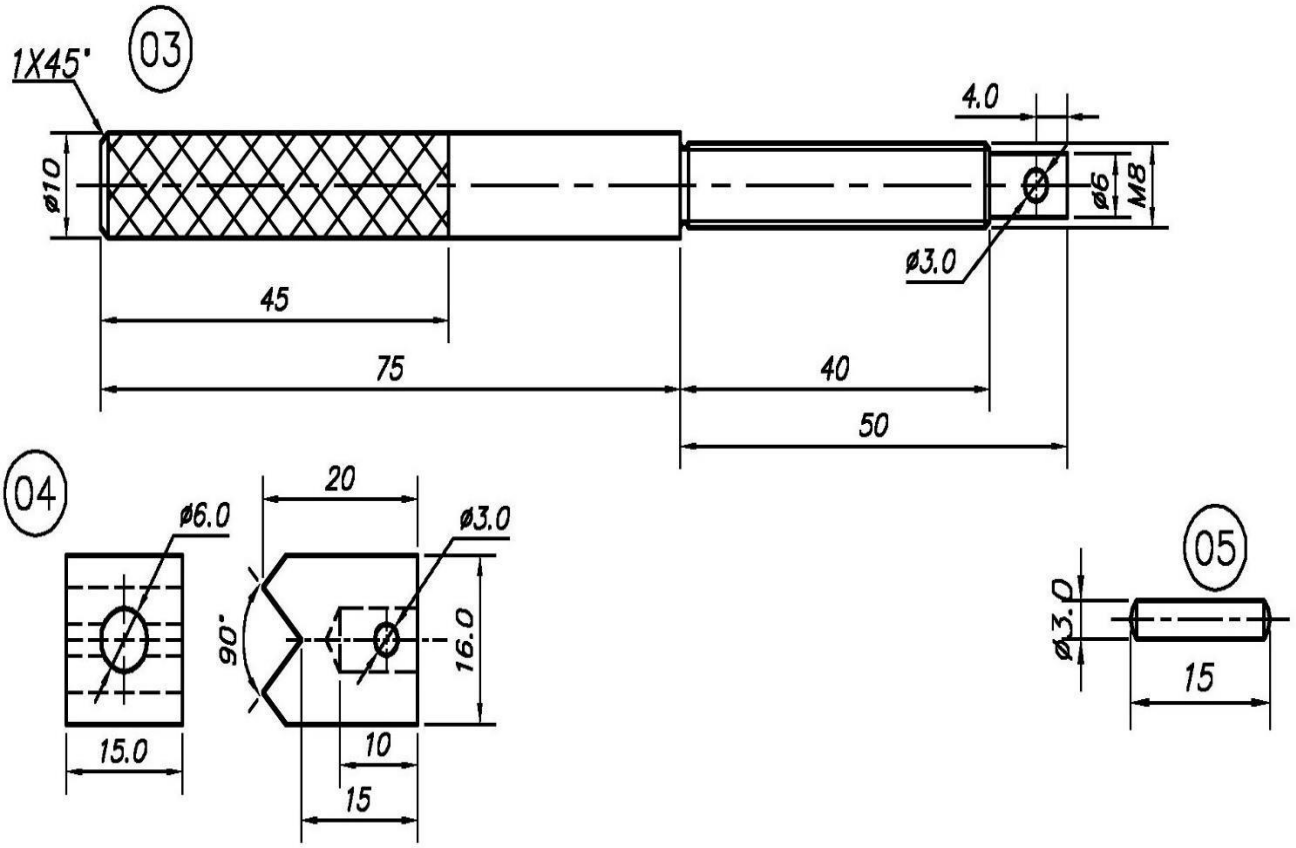

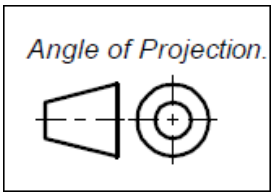

Create the Model using the given 2D drawing.

b) **Assemble all the parts using proper Assembly joints.**

c) **All sketches should be fully constrained.**

Marks Distribution

Model -	**15**
Assembly -	**10**
Dimensioning -	**15**
Total -	**40**

*** All unspecified chamfer to be considered as 1X45°.**

***All dimensions are in mm.**